3 fewer than

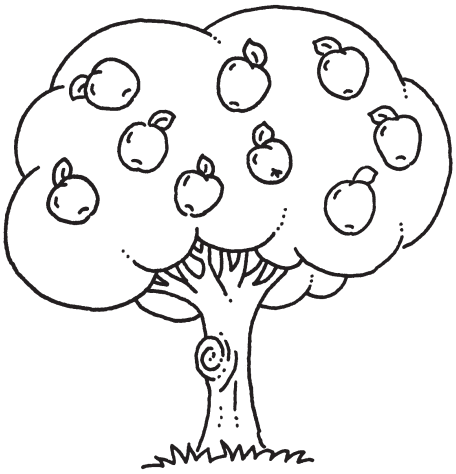

Count how many apples.

Draw 3 fewer apples on this tree.

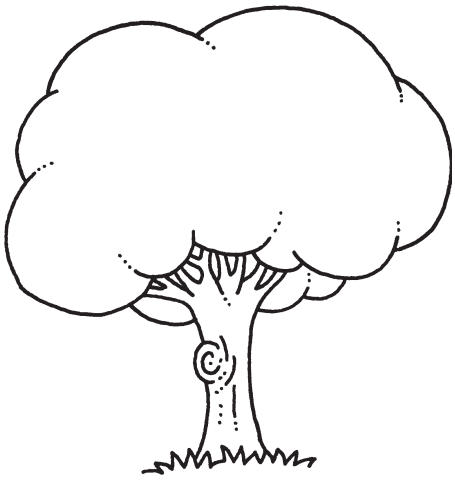

Count how many apples.

Draw 3 fewer apples on this tree.

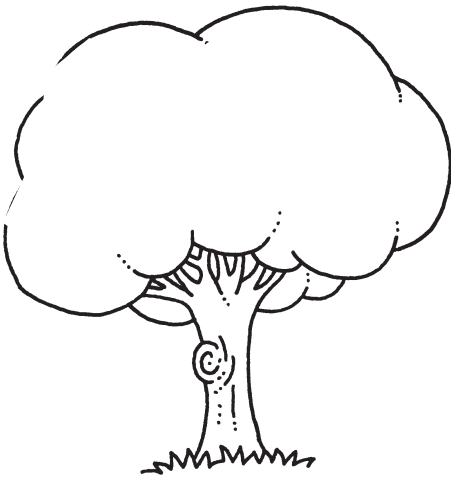

Count how many apples.

0 1 2 3 4 5 6 7 8 9 10

© Dorling Kindersley Limited [2010]

GREAT!SCHOOLS