Tens and ones

How many tens and ones do you see?

tens	ones
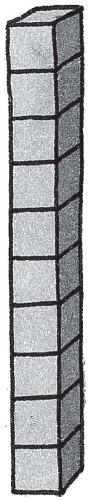	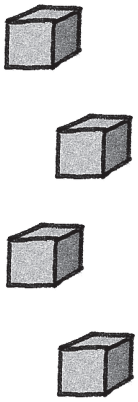
1	4

14

tens	ones
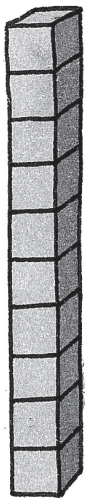	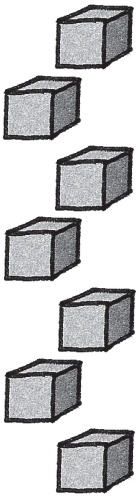

tens	ones
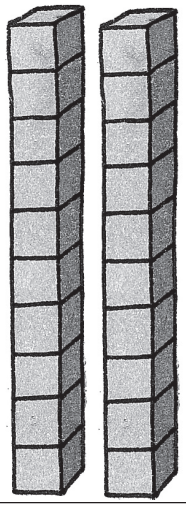	

Draw the tens and ones.

tens	ones
1	9

19

tens	ones
1	5

tens	ones
	3

© DK Publishing [2010]

Tens and ones

How many tens and ones do you see?

tens	ones
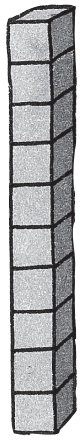	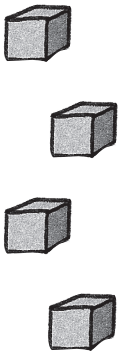
1	4

14

tens	ones
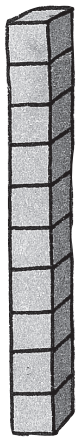	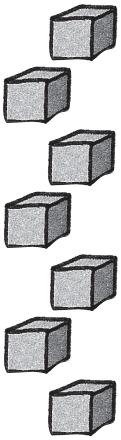
1	7

17

tens	ones
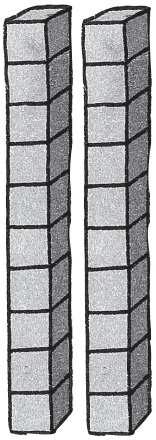	
2	0

20

Draw the tens and ones.

tens	ones
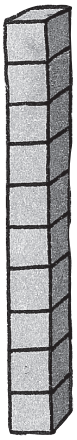	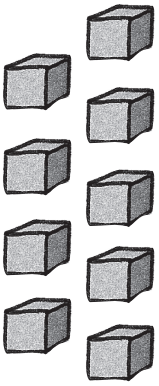
1	9

19

tens	ones
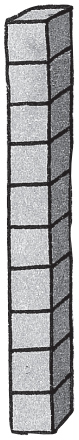	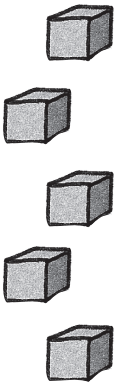
1	5

15

tens	ones
	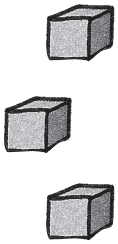
	3

3

Make sure that children understand that the *1* in *14* stands for 1 ten, but the *1* in 41 represents 1 one.

© DK Publishing [2010]