Adding to sets

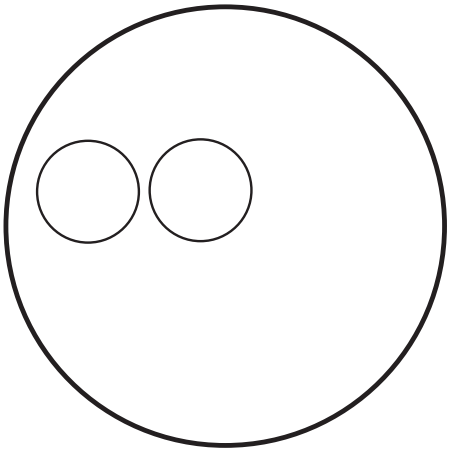

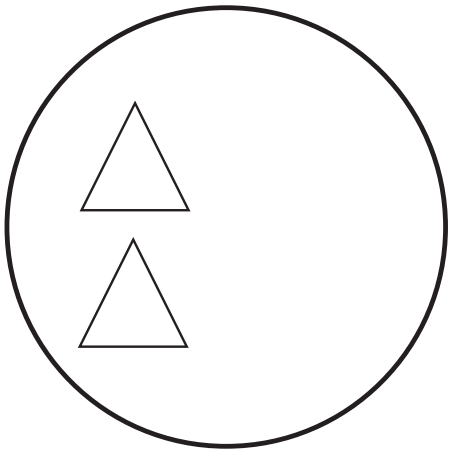

Draw 2 more.
Count how many
in the set.

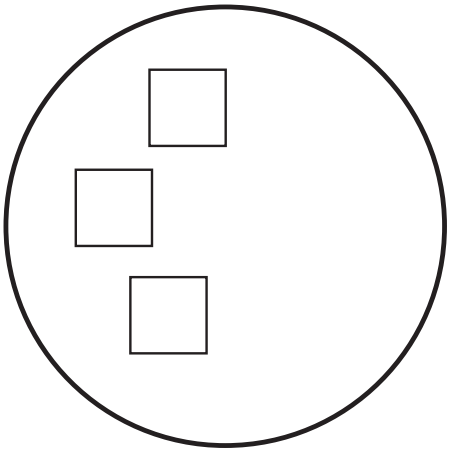

Draw 1 more.
Count how many
in the set.

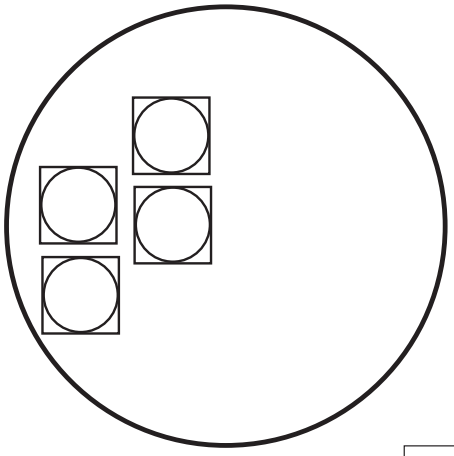

Draw 3 more.
Count how many
in the set.

Draw 4 more.
Count how many
in the set.

Draw a set of 6 triangles.

© Dorling Kindersley Limited [2010]